Würfelbild und Zahl zuordnen

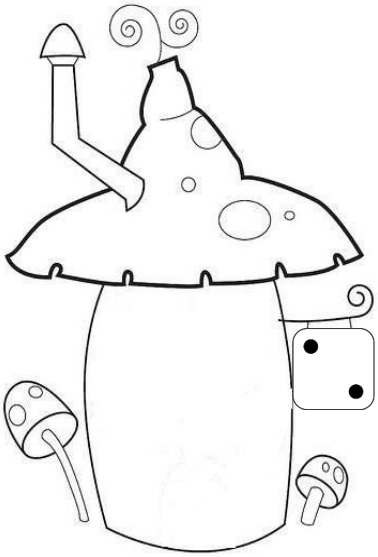

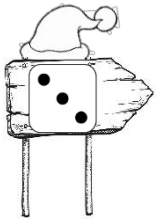

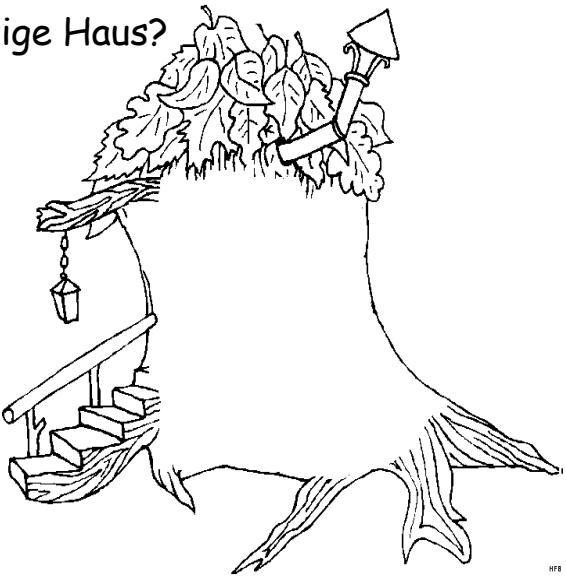

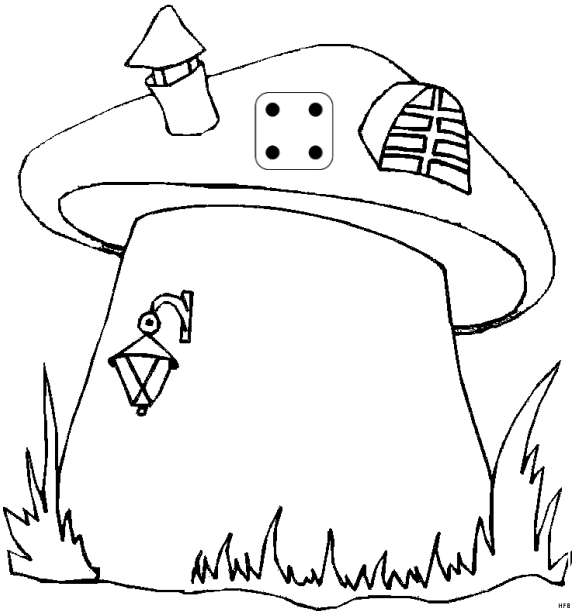

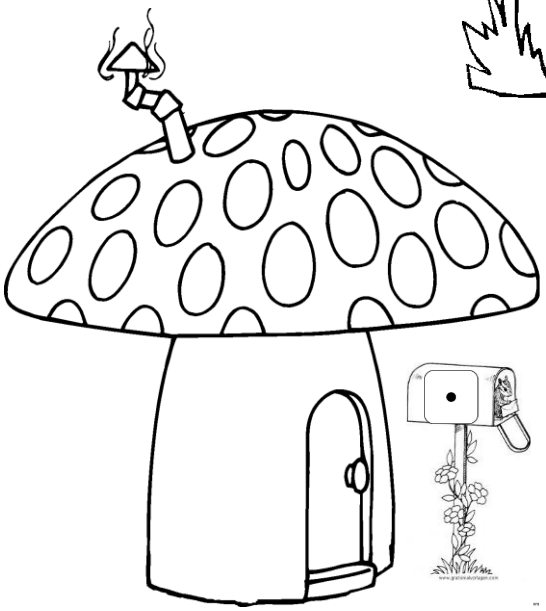

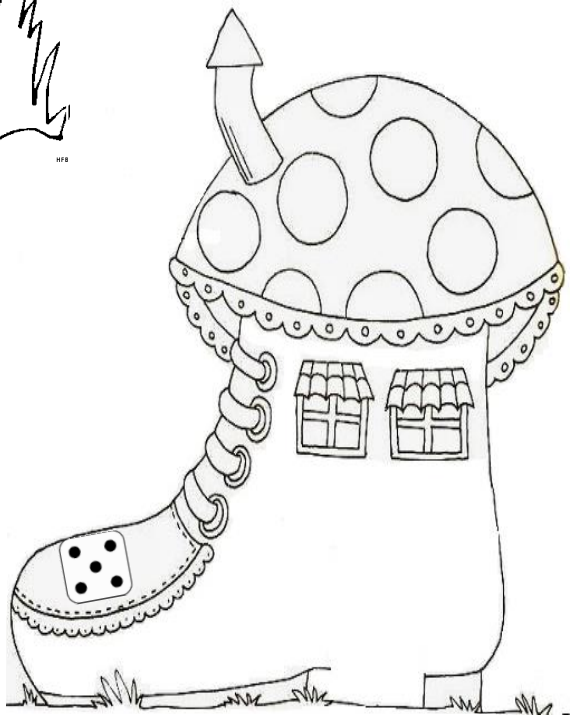

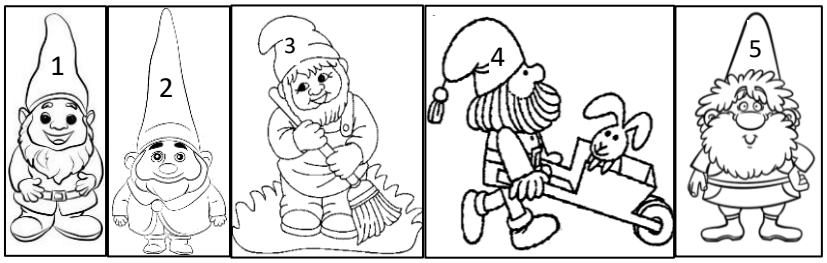

Schneide die Zwerge aus und klebe sie ins richtige Haus?

Ergänzen auf 10

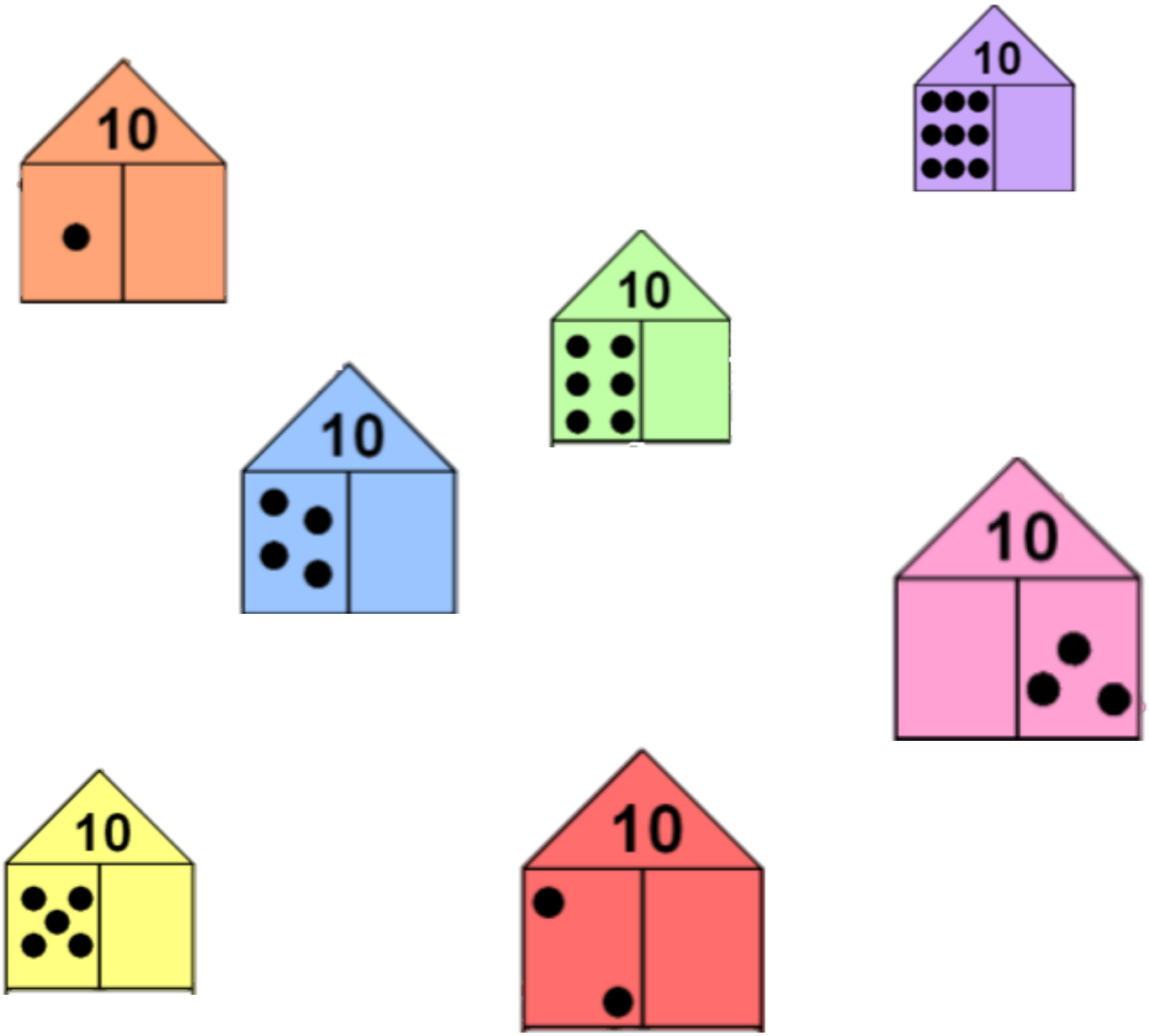

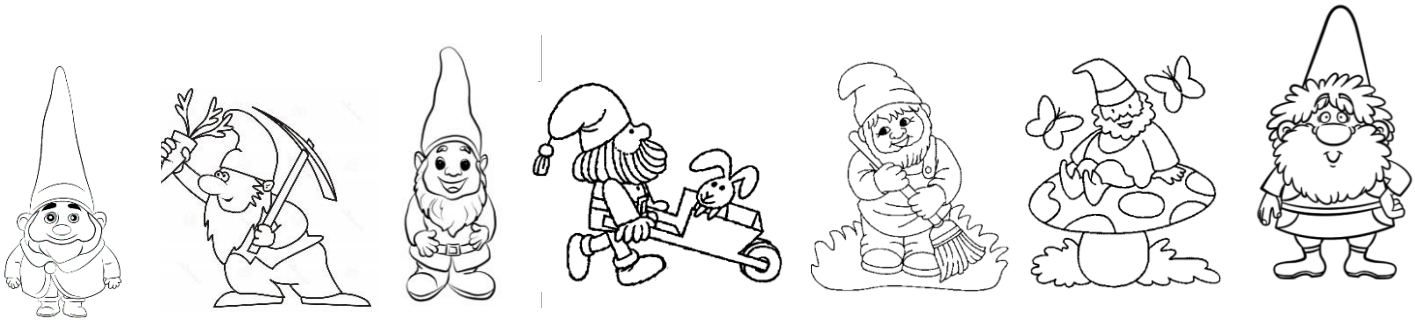

Jedes Zwergenhaus soll am Ende **10** runde Fenster haben. Hilf den Zwergen beim Hausbau und zeichne die fehlenden, runden Fenster. Die Zahlen unter den Zwergen werden dir eine Hilfe sein. Findest du am Ende heraus, welches Haus, welchem Zwerg gehört?

9	5	1	6	8	4	7